Insect house

1

7 + 8 = 15

8 + 7 = ☐

15 – 8 = ☐

15 – 7 = ☐

2

9 + 6 = ☐

6 + 9 = ☐

15 – 6 = ☐

15 – 9 = ☐

3

5 + 10 = ☐

10 + 5 = ☐

15 – 10 = ☐

15 – 5 = ☐

4

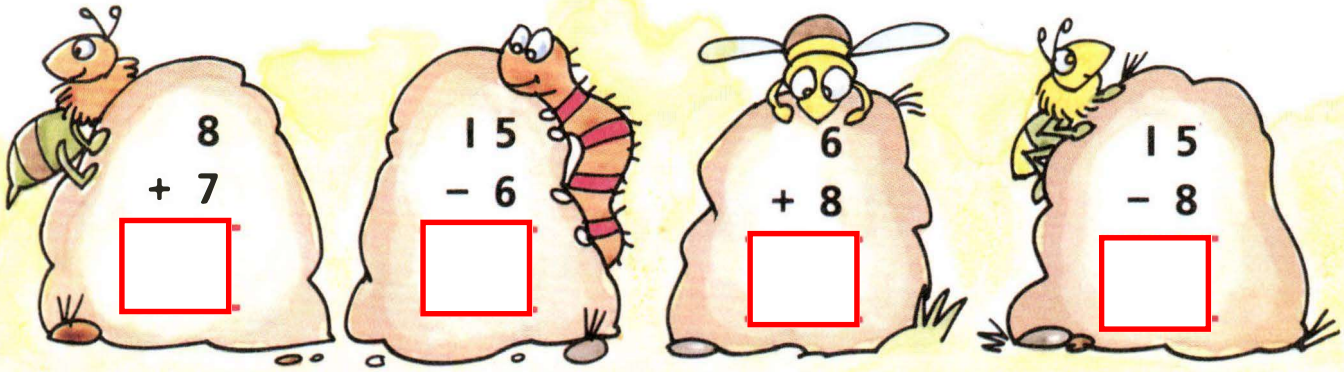

Tick the insect with the **even** answer.