Capacity

Quiz

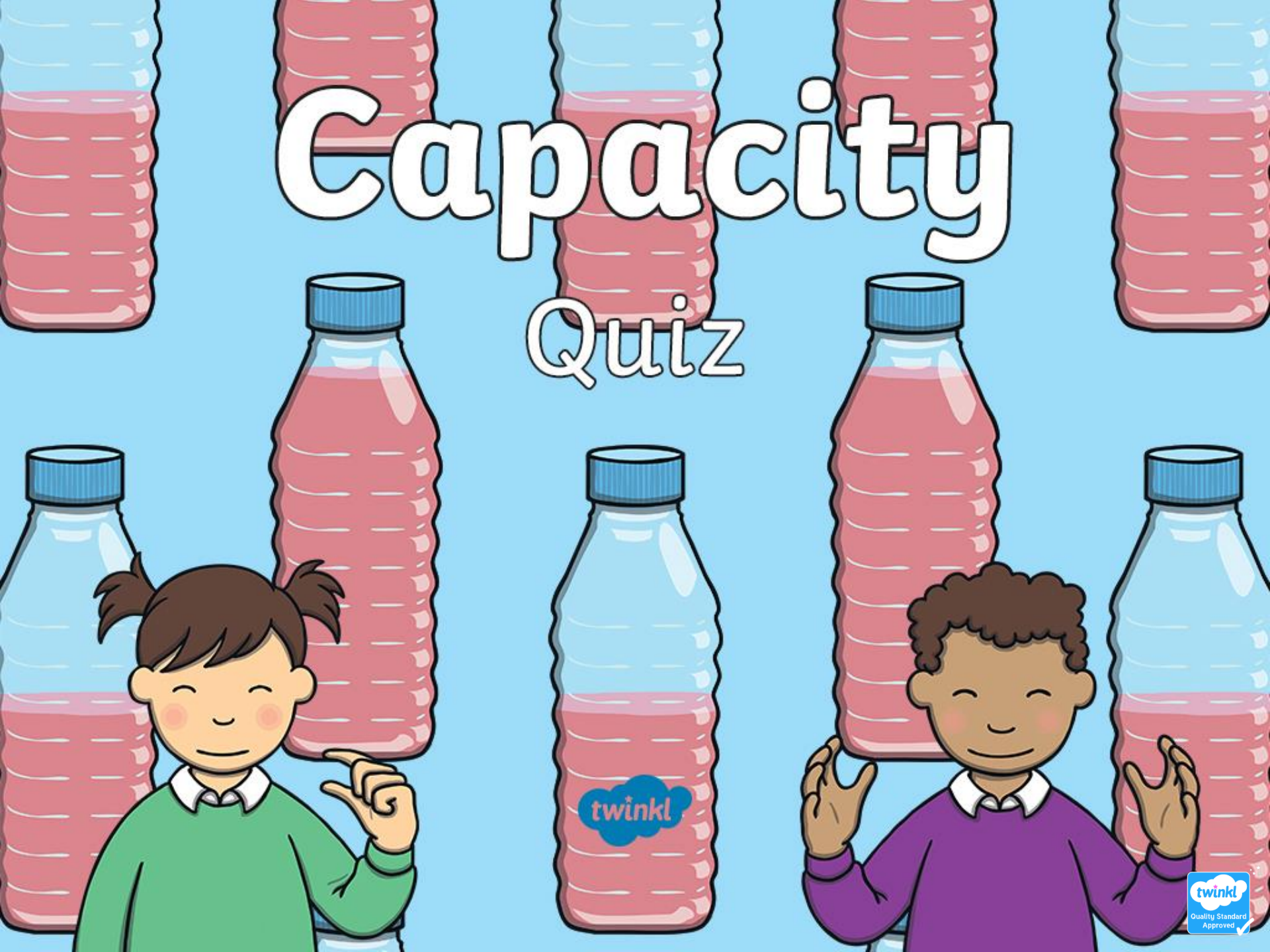

Are You Ready?

There are 5 questions in this quiz.
They are all to do with measuring capacity.

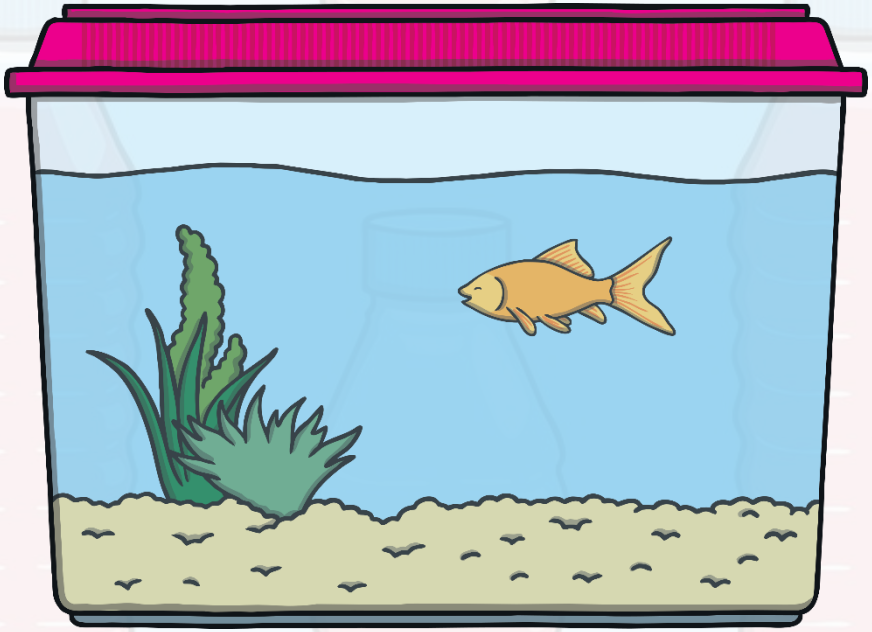

Each question is multiple choice.

twinkl.com

Question 1

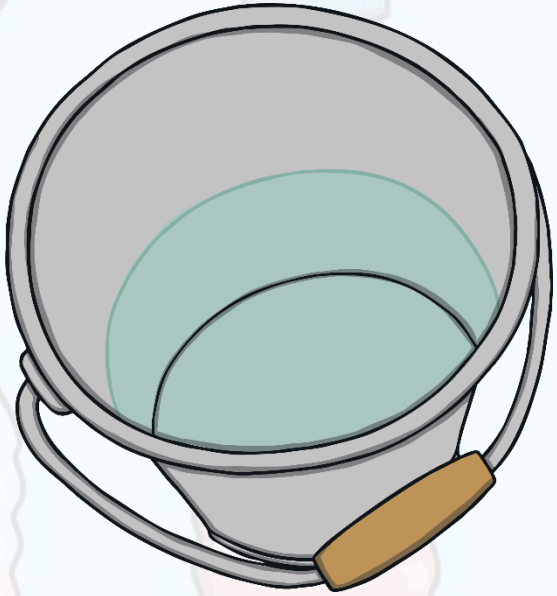

It takes 10 cups of water to fill this bucket.
How many cups will it take for the bucket to be half full?

a. 4 cups

b. 7 cups

c. 5 cups

d. 9 cups

Half of 10 is 5. So to fill half the bucket, you need 5 cups of water.

twinkl.com

Question 2

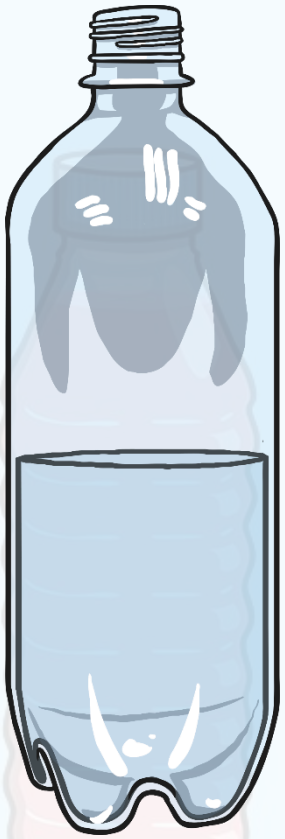

How full is this bottle?

a. full

b. nearly full

c. half full

d. nearly empty

The water is half way up the bottle.

twinkl.com

Question 3

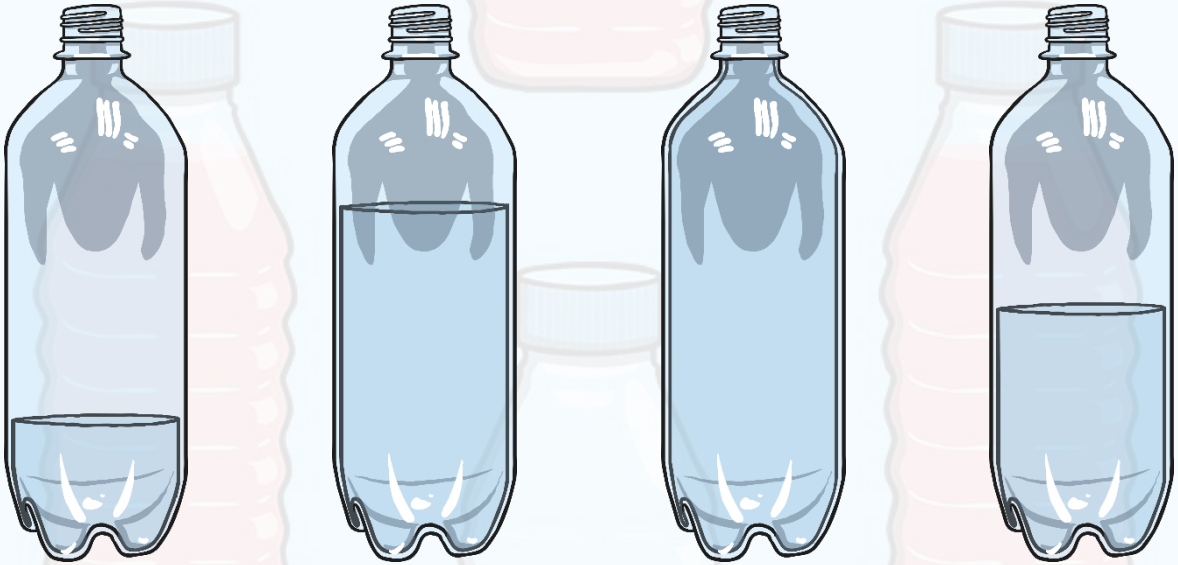

Which bottle is **nearly full**?

a b c d

Bottle b is nearly full.

twinkl.com

Question 4

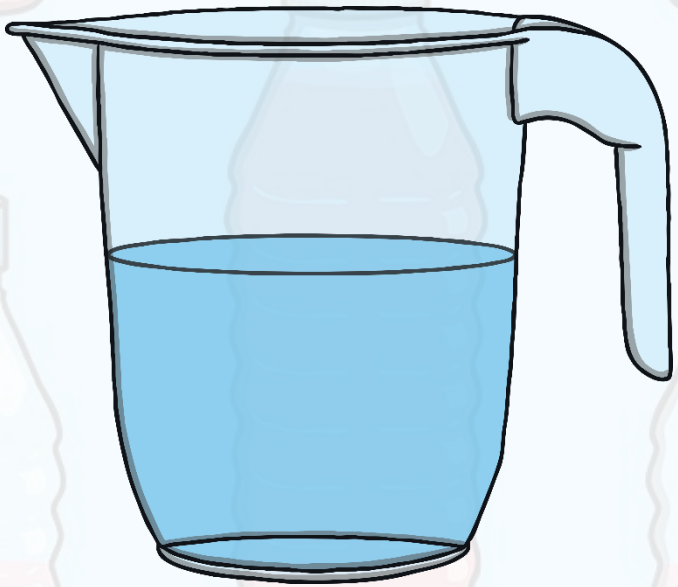

This jug contains 4 litres of water when it is full.
Estimate how much water is in the jug.

a. 1 litre

b. 2 litres

c. 3 litres

d. 4 litres

The jug is approximately half full. Half of 4 is 2.

twinkl.com

Question 5

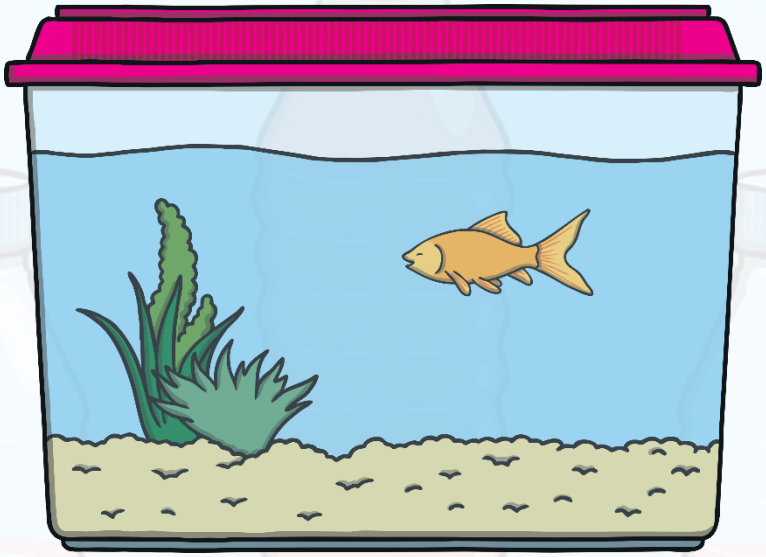

This fish tank contains 11 litres when it is half full.
How much does it contain when it is full?

a. 20 litres

b. 21 litres

c. 22 litres

d. 24 litres

2 × 11 = 22 so the fish tank contains 22 litres when it is full.

twinkl.com

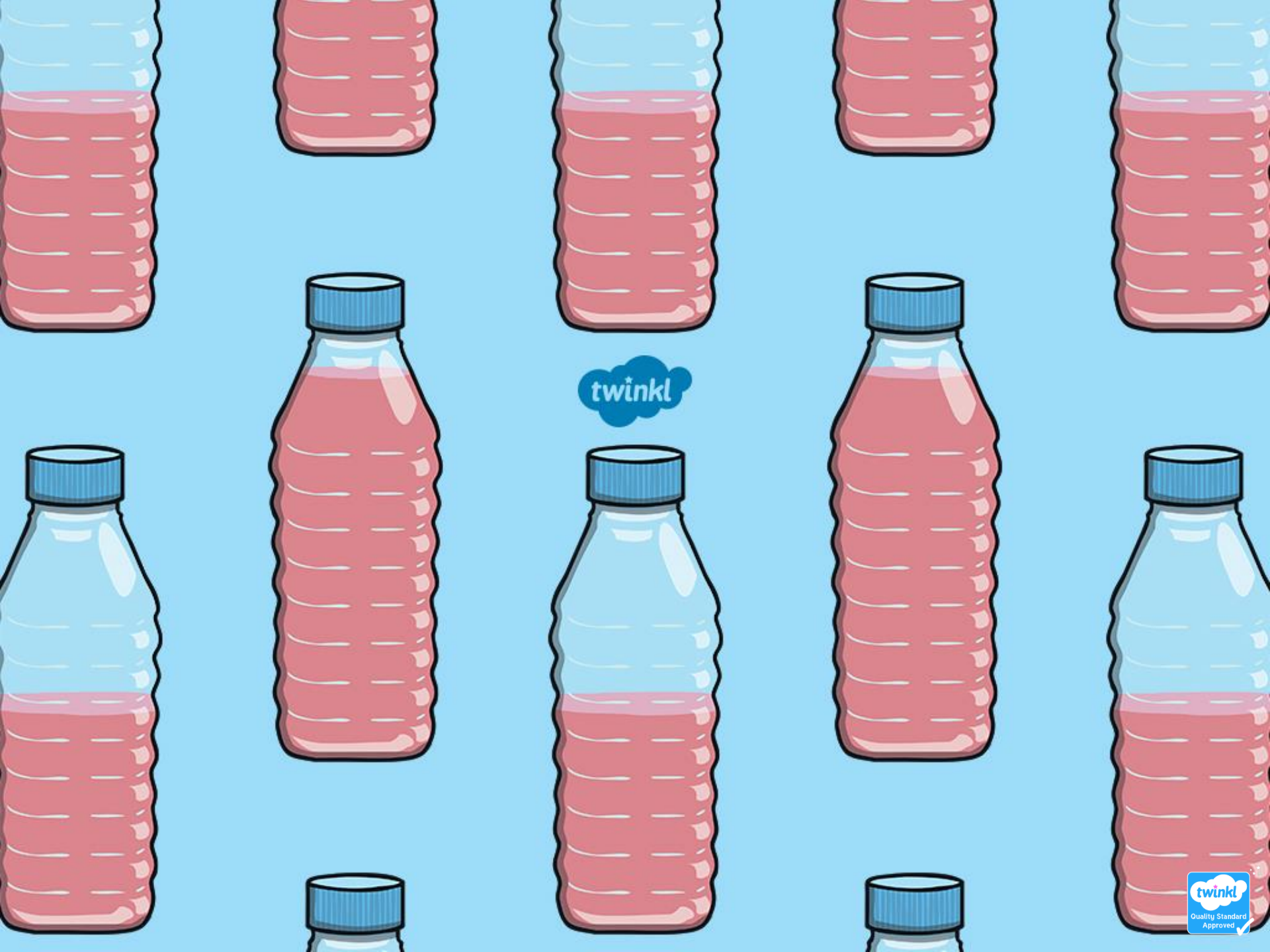
twinkl
twinkl
Quality Standard
Approved