Name .....

Capacity

Draw something that:

1.

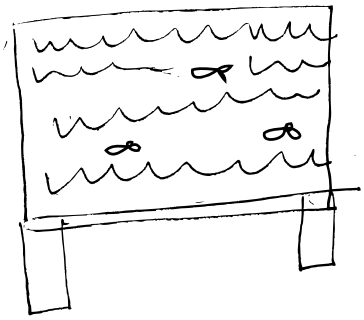

holds more than a bucket

2. **holds less** than a saucer

3. **holds about the same** as a mug

4. **holds more** than a sink

5. **holds less** than a pen-lid

6. **holds more** than a lunchbox

7. Which of the things you have drawn do you think holds:

the most?_____ the least?_____

I can compare the capacities of containers

Measure: Experiencing

Heinemann Active Maths First Level Beyond Number PPM © Pearson Education Limited 2011