Measurement

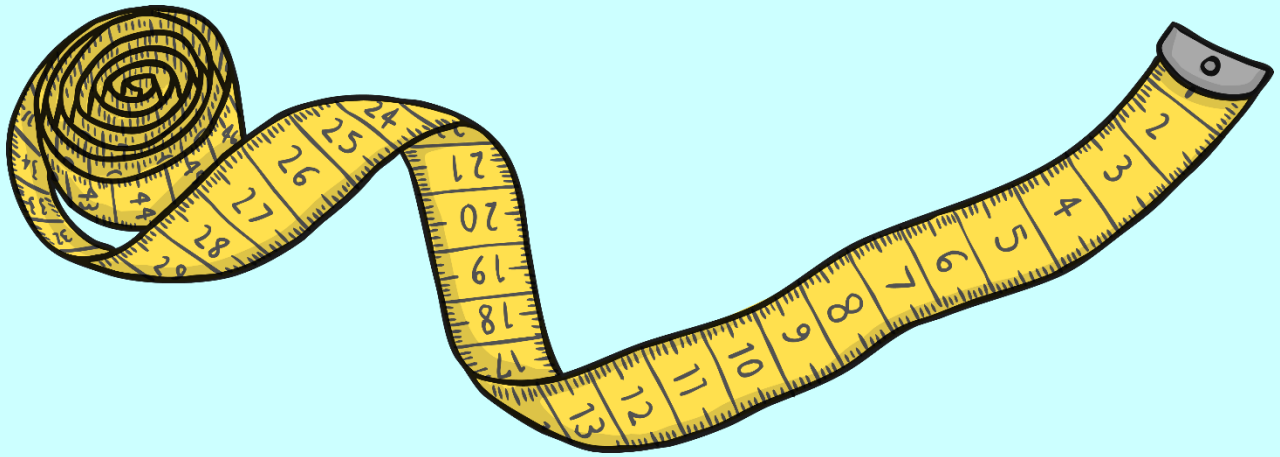

www.twinkl.co.uk
Copyright © 2010 twinkl Ltd

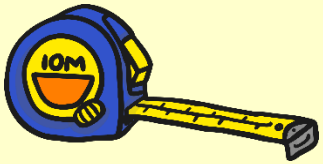

LO: To measure using the appropriate units

- Know how many mm to 1cm
- Know how many cm to 1 m
- Understand different units are appropriate for different sized measurements.
- Know to measure from 0

www.twinkl.co.uk
Copyright © 2010 twinkl Ltd

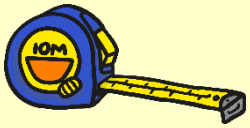

How many millimetres (mm) are there in 1 centimetre (cm)?

How many centimetres (cm) are there in 1 metre (m)?

www.twinkl.co.uk
Copyright © 2010 twinkl Ltd

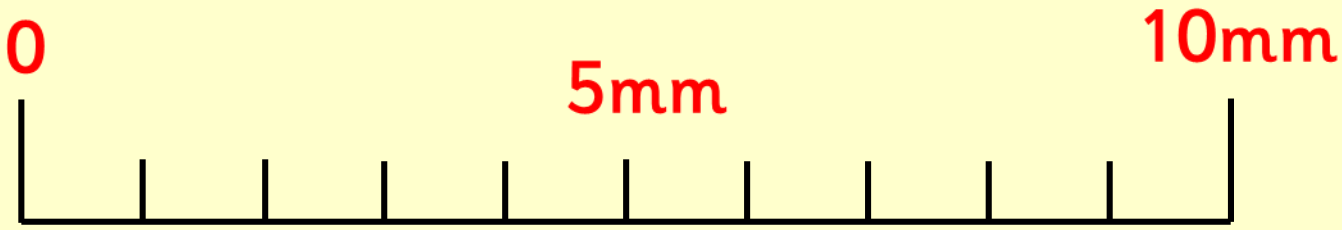

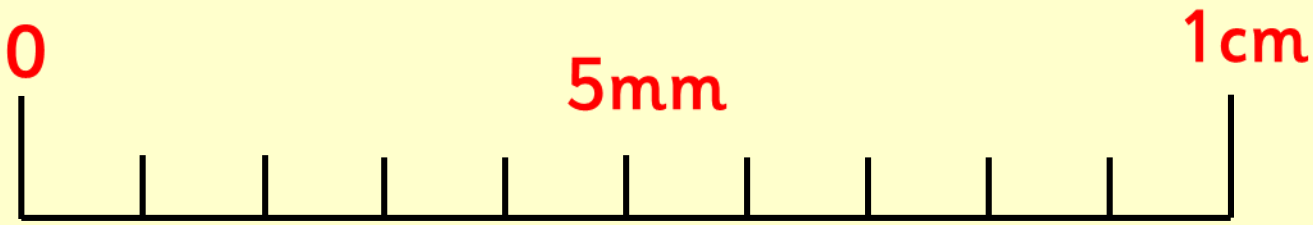

There are 10 millimetres (mm) in 1 centimetre (cm).

www.twinkl.co.uk
Copyright © 2010 twinkl Ltd

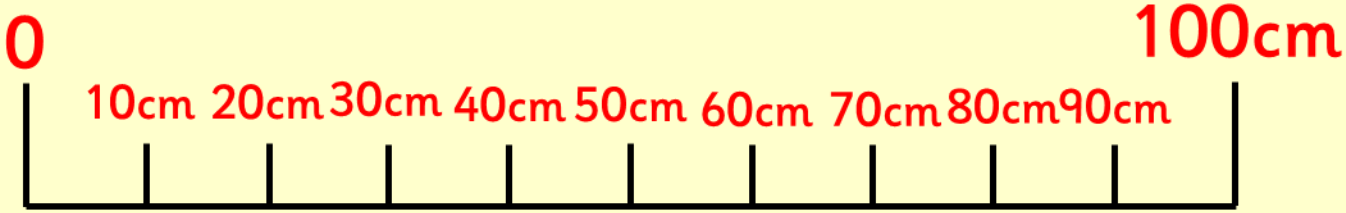

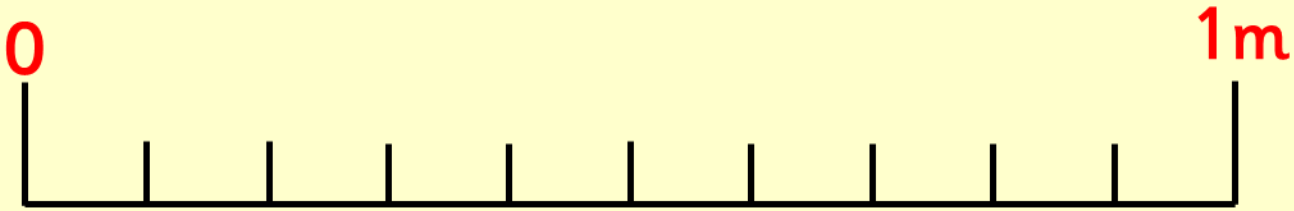

There are 100 centimetres (cm) to 1 metre (m)

www.twinkl.co.uk
Copyright © 2010 twinkl Ltd

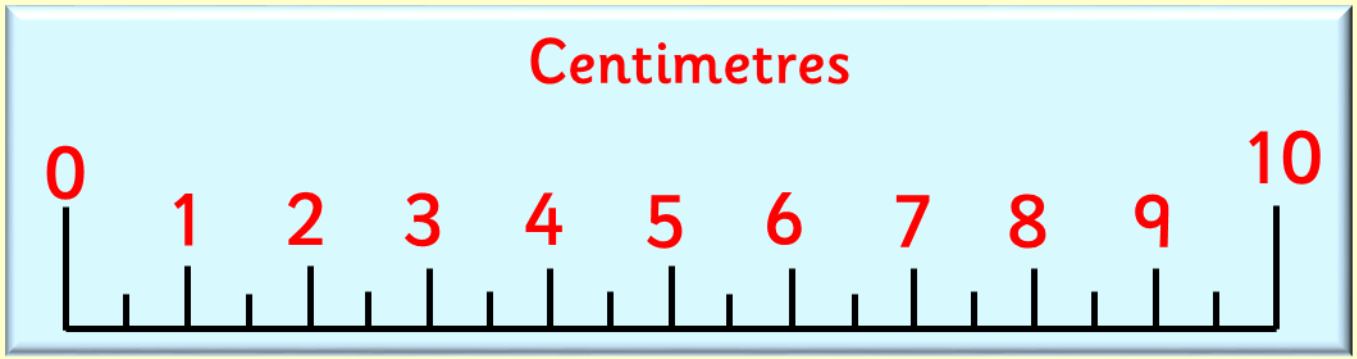

Where is the correct part of a ruler to measure from?

Always start measuring from 0!

twinkl
www.twinkl.co.uk
Copyright © 2010 twinkl Ltd

Why do you think it is important we know how to measure length, width and height?

What might you want to measure?

www.twinkl.co.uk
Copyright © 2010 twinkl Ltd

Bonus Question!

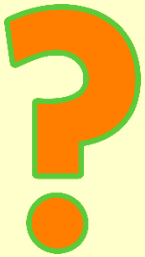

What is the missing number?

1cm = 10 mm

1m = 100cm

1m = ? mm

www.twinkl.co.uk
Copyright © 2010 twinkl Ltd

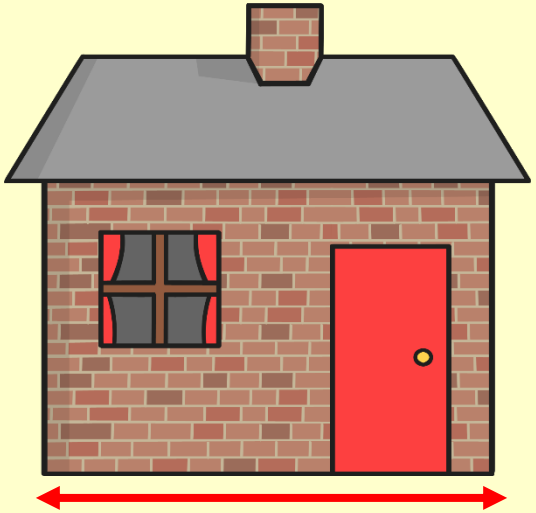

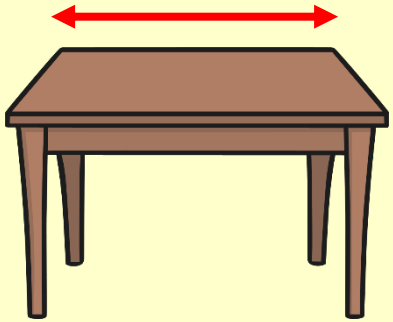

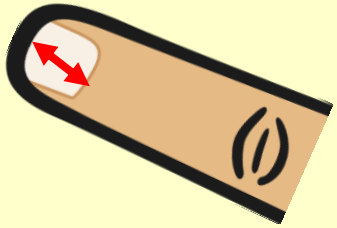

Which unit would be the most appropriate to measure each of these?

metre (m) millimetre (mm) centimetre (cm)

www.twinkl.co.uk
Copyright © 2010 twinkl Ltd

There is no wrong answer when it comes to measuring as long as the measurement is accurate, but there is always one measurement which is the most appropriate to use.

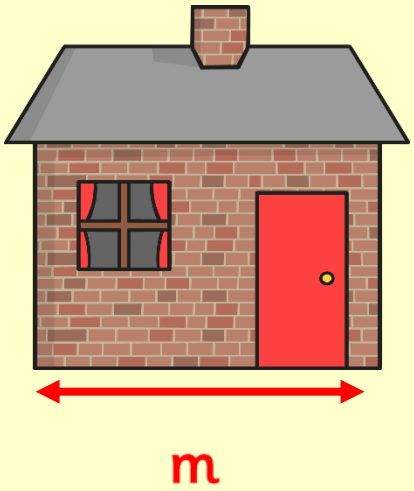

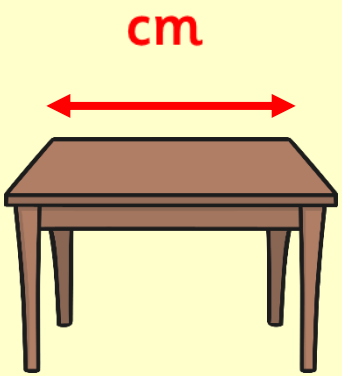

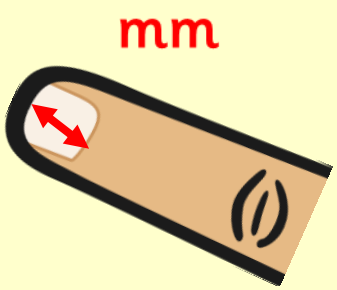

It is much easier to record the width of a house being 12m rather than 1200cm or 12000mm, just like it is easier to measure your fingernails in mm rather than m.

www.twinkl.co.uk
Copyright © 2010 twinkl Ltd

What might you measure in mm?

What might you measure in cm?

What might you measure in m?

twinkl www.twinkl.co.uk
Copyright © 2010 twinkl Ltd

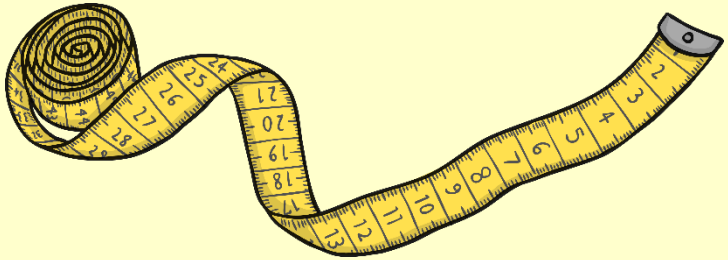

Sometimes when you are measuring, you might need to use 2 units to get an accurate measurement.

This happens when you can't measure to the next current unit.

www.twinkl.co.uk
Copyright © 2010 twinkl Ltd

If you ever measure using 2 units, always start with the biggest first.

This bookcase was being measured in m, since it is longer than 3m, we count the cm too.

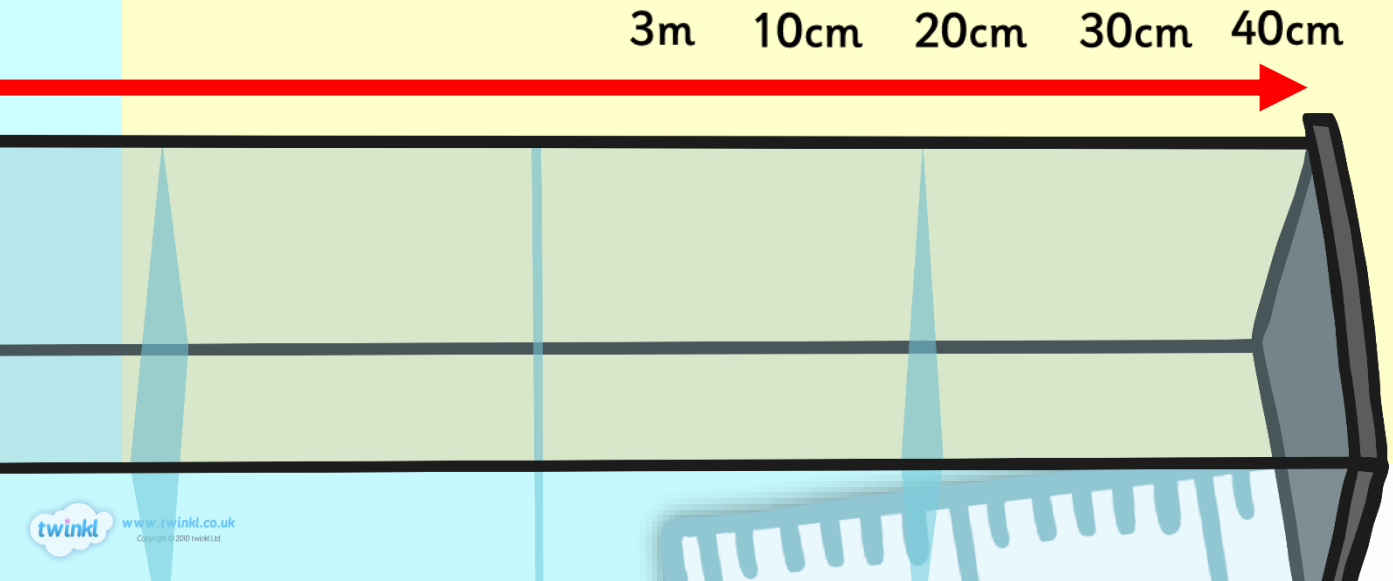

How long is this display case?

twinkl
www.twinkl.co.uk
Copyright © 2010 twinkl Ltd

This pencil is being measured in centimetres, but it is between 6cm and 7cm, we need to use millimetres to get an accurate measurement.

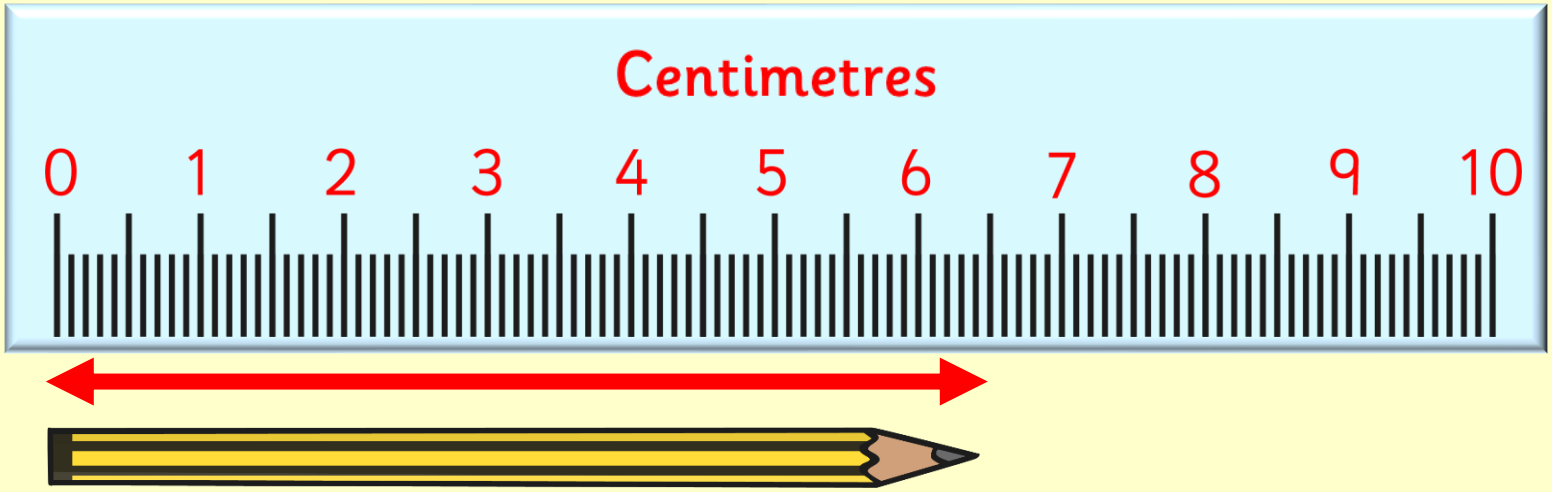

Using cm and mm, how long is this pencil?

www.twinkl.co.uk
Copyright © 2010 twinkl Ltd

Task

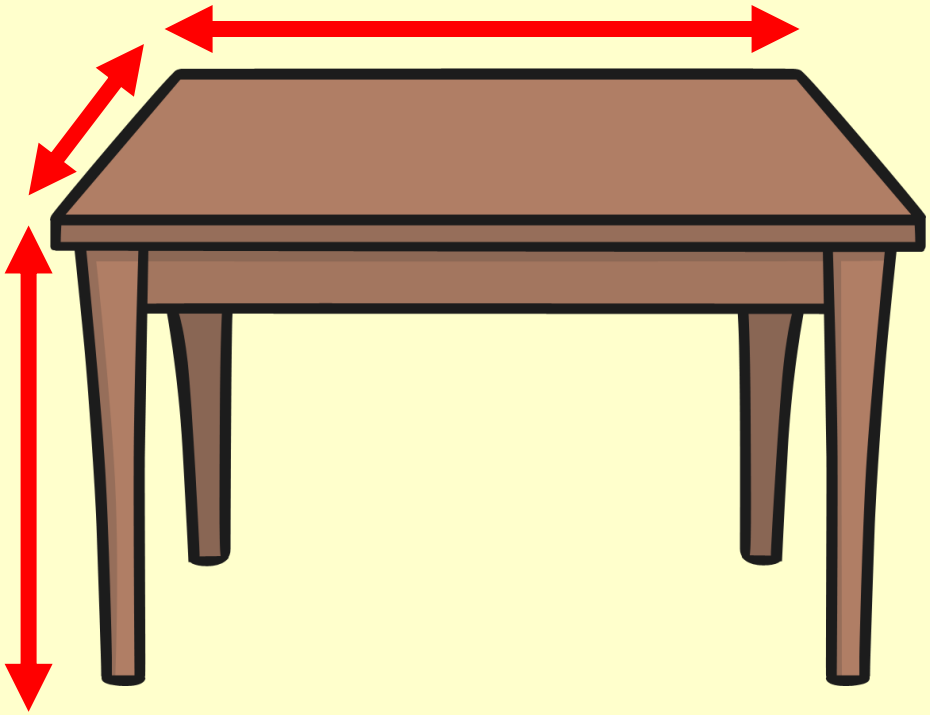

Now measure the width, height and length of a table or desk in the most appropriate measurement units.

www.twinkl.co.uk
Copyright © 2010 twinkl Ltd

Plenary

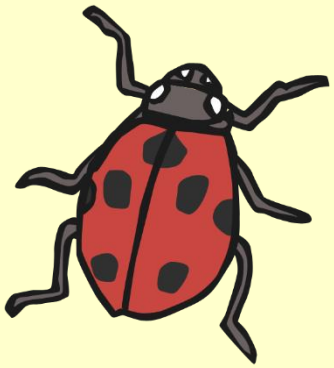

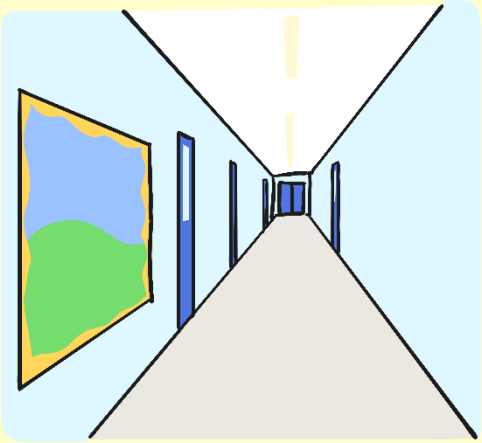

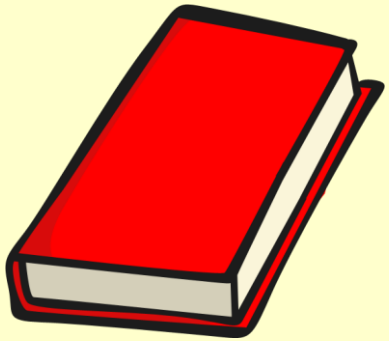

Which unit (mm, cm or m) would be most appropriate to measure each of these?

a) An insect

b) A book

c) A corridor

www.twinkl.co.uk
Copyright © 2010 twinkl Ltd

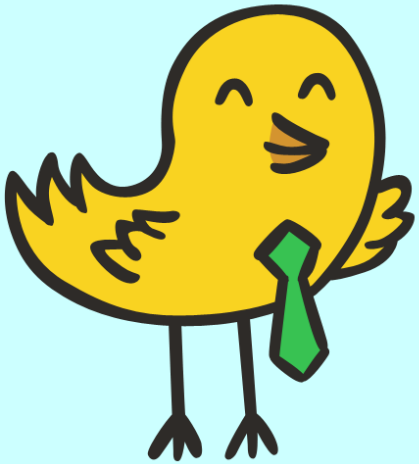

THE END

www.twinkl.co.uk
Copyright © 2010 twinkl Ltd