Can you find two different ways to make each amount using the coins provided? Circle the coins.

51p	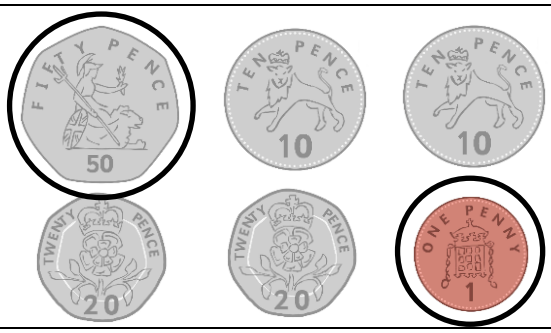	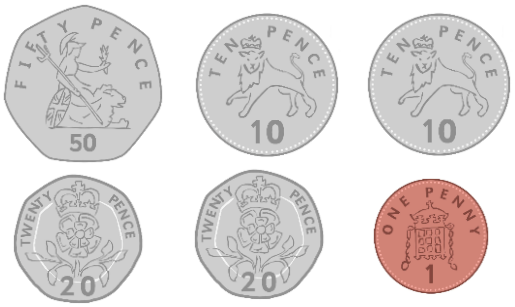
85p	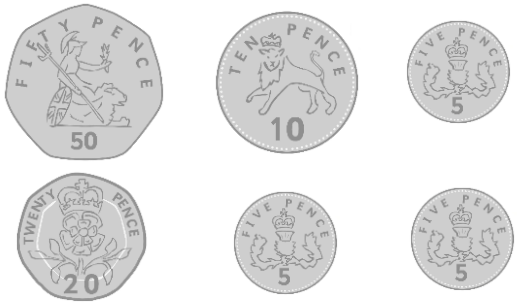	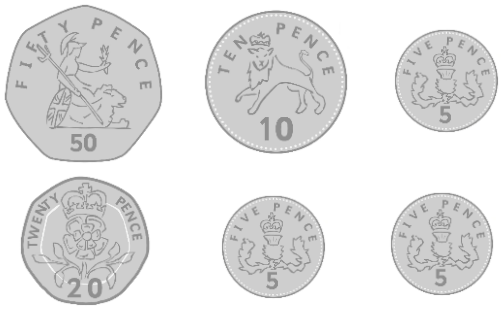
£1.20	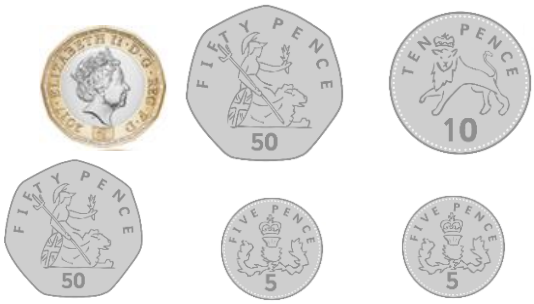	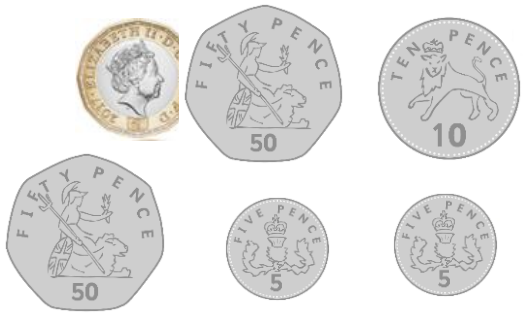
£2.20	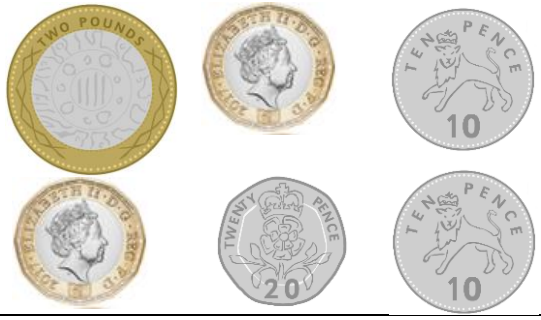	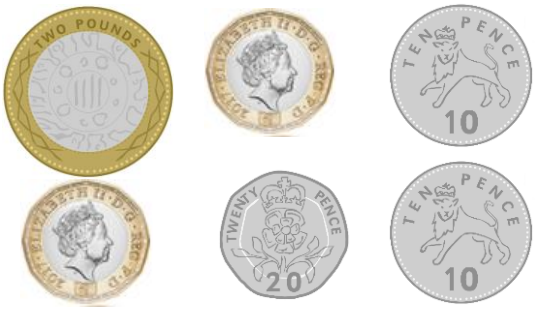
£2.11	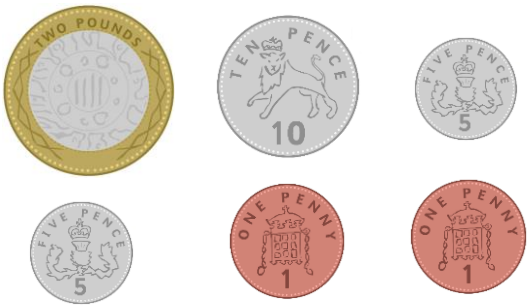	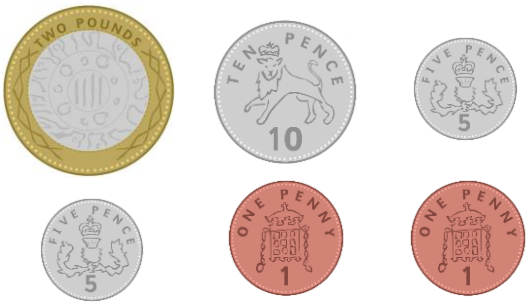
£3.07	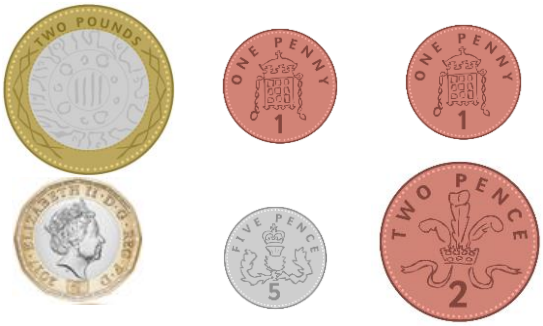	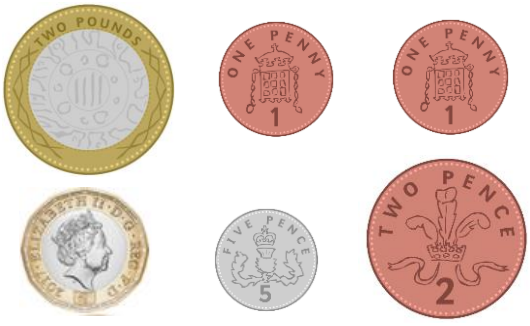

Can you find two different ways to make each amount using the coins provided? Circle the coins.