Fractions of Amounts

Find half of these amounts. Use counters or buttons to help, or draw a circle around half to find the answer. The first one has been done for you.

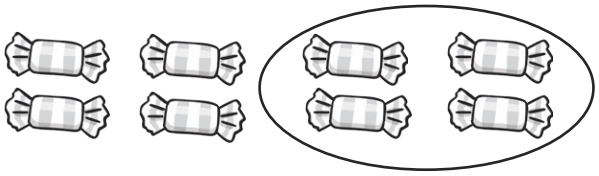

8 sweets

half of 8 is 4

$\frac{1}{2}$ of 8 = 4

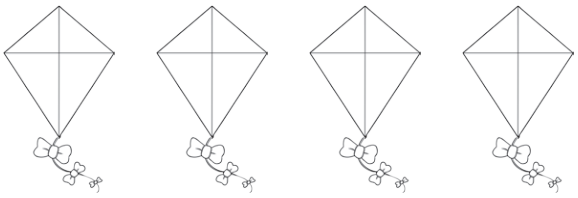

☐ kites

half of ☐ is ☐

$\frac{1}{2}$ of ☐ = ☐

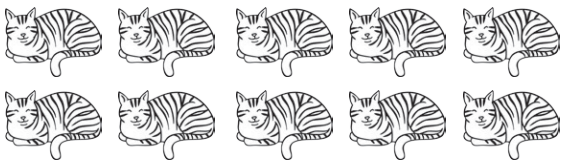

☐ cats

half of ☐ is ☐

$\frac{1}{2}$ of ☐ = ☐

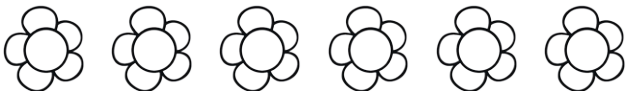

☐ flowers

half of ☐ is ☐

$\frac{1}{2}$ of ☐ = ☐

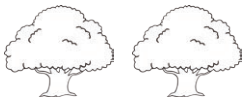

☐ trees

half of ☐ is ☐

$\frac{1}{2}$ of ☐ = ☐

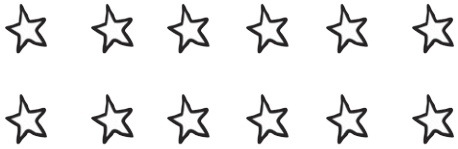

☐ stars

half of ☐ is ☐

$\frac{1}{2}$ of ☐ = ☐

visit twinkl.com

Fractions of Amounts

Find half of these amounts. Use counters or buttons to help, or draw a circle around half to find the answer. The first one has been done for you.

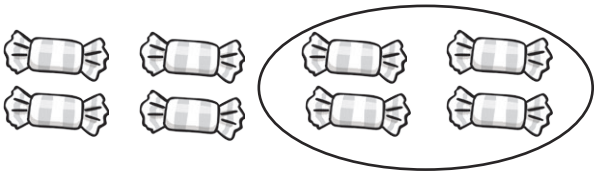

8 sweets

half of 8 is 4

$\frac{1}{2}$ of 8 = 4

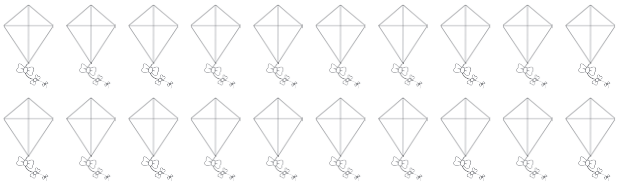

half of ☐ is ☐

☐ kites

$\frac{1}{2}$ of ☐ = ☐

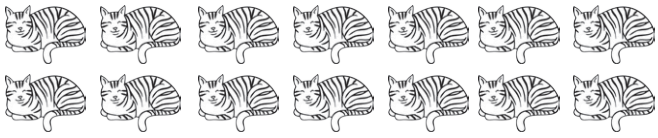

half of ☐ is ☐

☐ cats

$\frac{1}{2}$ of ☐ = ☐

Now try these:

Draw 12 stars then find half.

Draw 16 flowers then find half.

visit twinkl.com